Theory of Music Grade 7

November 2009

TRINITY GUILDHALL

Your full name (as on appointment slip). Please use BLOCK CAPITALS.

_____

Your signature

_____

Registration number

_____

Centre

_____

Instructions to Candidates

1. The time allowed for answering this paper is **three (3) hours**.
2. Fill in your name and the registration number printed on your appointment slip in the appropriate spaces on this paper, and on any other sheets that you use.
3. **Do not open this paper until you are told to do so.**
4. This paper contains **seven (7) sections** and you should answer all of them.
5. Read each question carefully before answering it. Your answers must be written legibly in the spaces provided.
6. You are reminded that you are bound by the regulations for written examinations displayed at the examination centre and listed on page 4 of the current edition of the written examinations syllabus. In particular, you are reminded that you are not allowed to bring books, music or papers into the examination room. Bags must be left at the back of the room under the supervision of the invigilator.
7. If you leave the examination room you will not be allowed to return.

Examiner's use only:

1	
2	
3	
4	
5	
6	
7	
Total	

Section 1 (20 marks)

Boxes for examiner's use only

1.

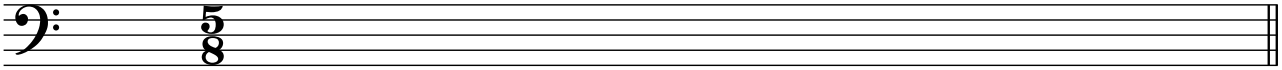

1 Write a one-octave C♯ harmonic minor scale ascending then descending, in a rhythm to fit the given time signature. Use rests between some degrees of the scale. Use a key signature.

1.

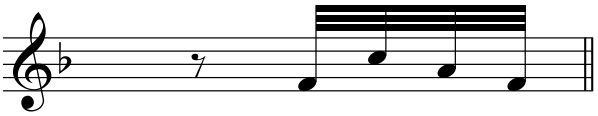

2 Write in the correct time signature.

1.

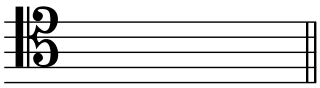

3 Write the key signature for G♭ major.

1.

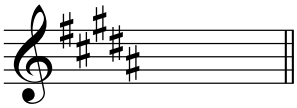

4 Which note is the leading note of the minor key shown by this key signature?

_____

1.

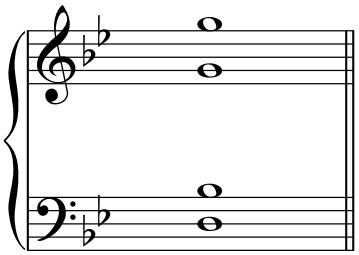

5 Label this chord with figured bass.

1.6 Write the note names of the notes in a dominant 7th chord in the key of A major.

_____

Boxes for examiner's use only

1.7 Name five types of movement often found in a Baroque suite. _____

_____

_____

_____

1.8 What is a **Tierce de Picardie**? _____

_____

_____

_____

1.9 What are the approximate dates of the Baroque period and why are they approximate?

_____

_____

_____

1.10 Why are diminished 7th chords useful for modulation to a new key? _____

_____

_____

_____

Section 2 (10 marks)

Boxes for examiner's use only

2.

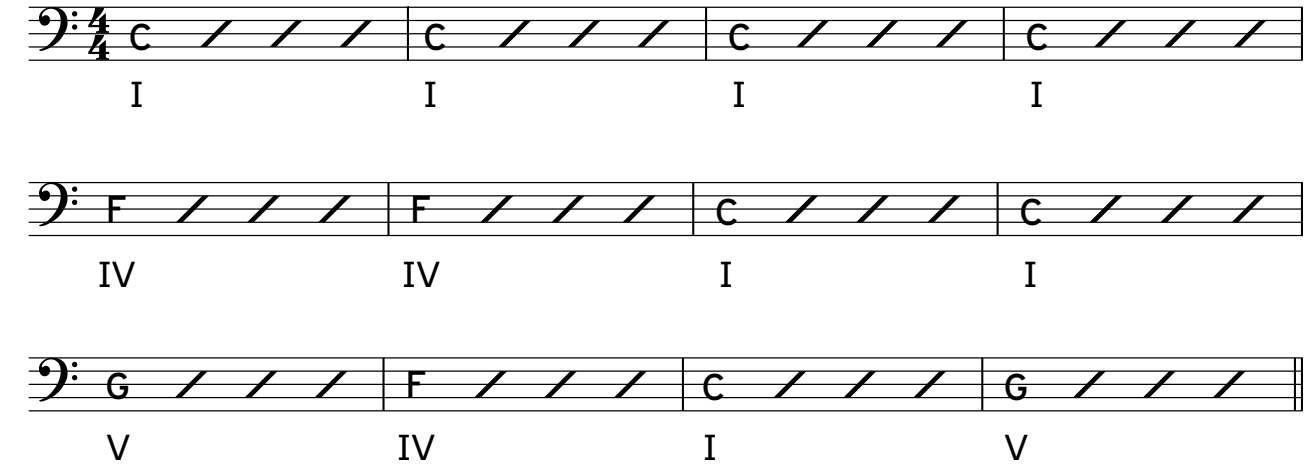

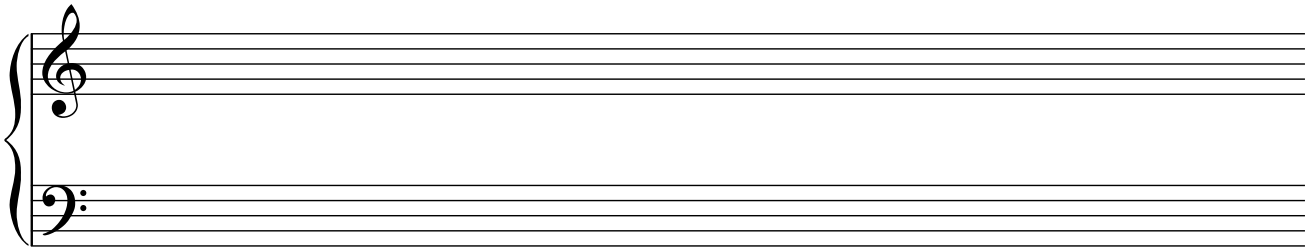

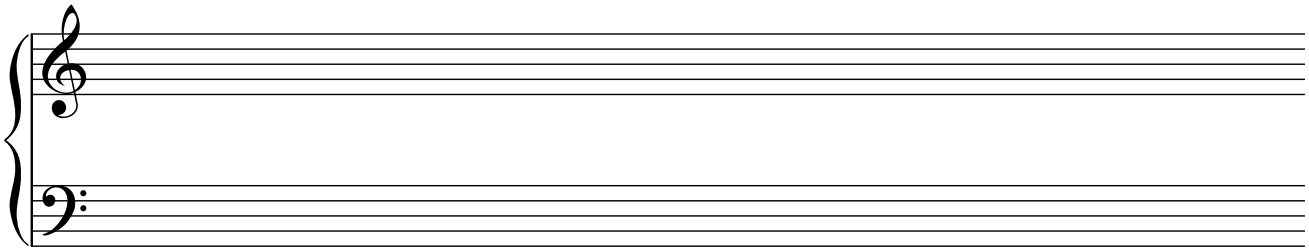

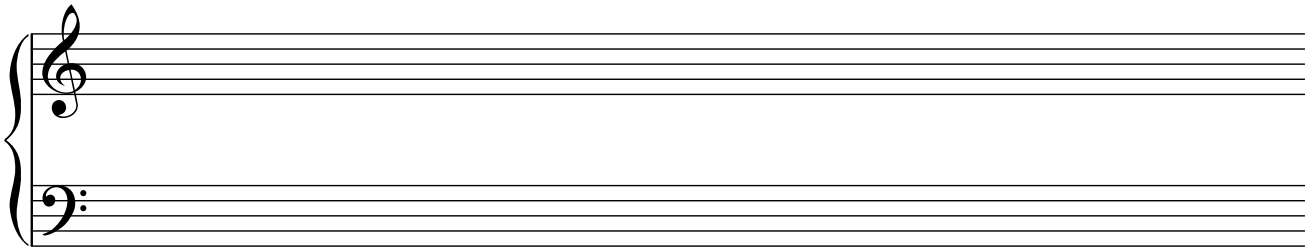

1 Transpose this 12-bar blues chord progression into A♭ major with Roman numerals below the stave and chord symbols above. Then fill in the keyboard part with a vamp of your choice. Use shorthand where appropriate.

Boxes for examiner's use only

Section 3 (15 marks)

3.

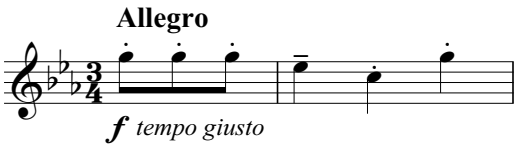

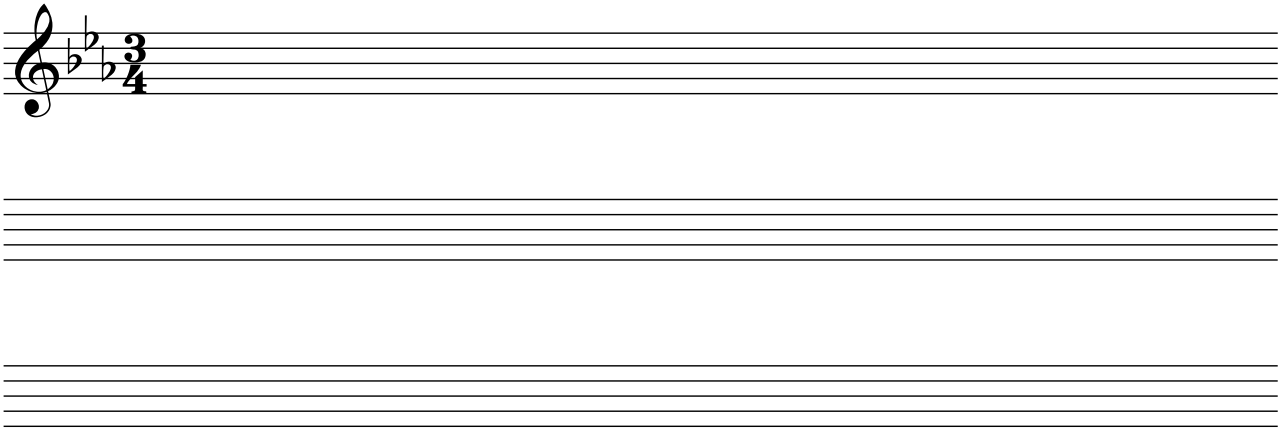

1 Write an 8-bar melody in C minor for oboe. You may use the following as a start if you wish:

Section 4 (10 marks)

4.1 Here is a chord progression. Make a harmonic sequence by repeating it one note lower each time to complete the phrase.

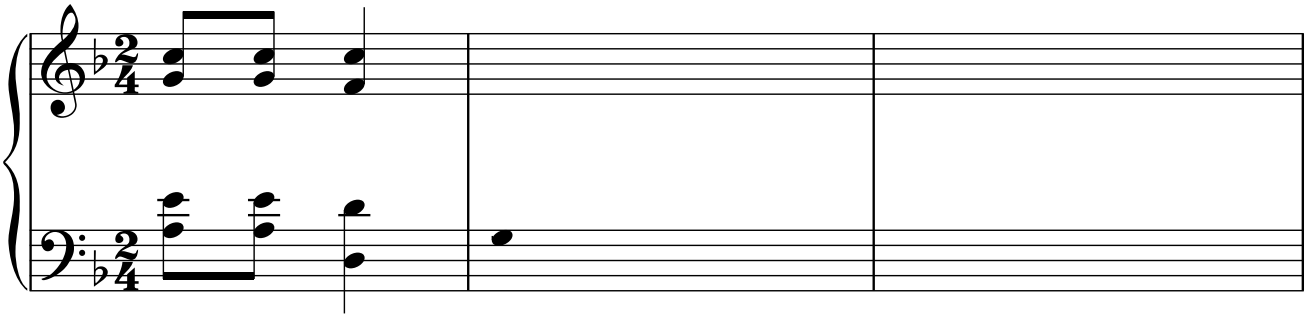

(D minor)

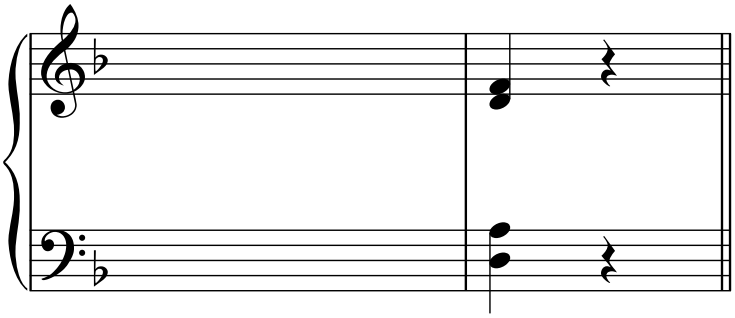

Boxes for examiner's use only

Section 5 (10 marks)

5.

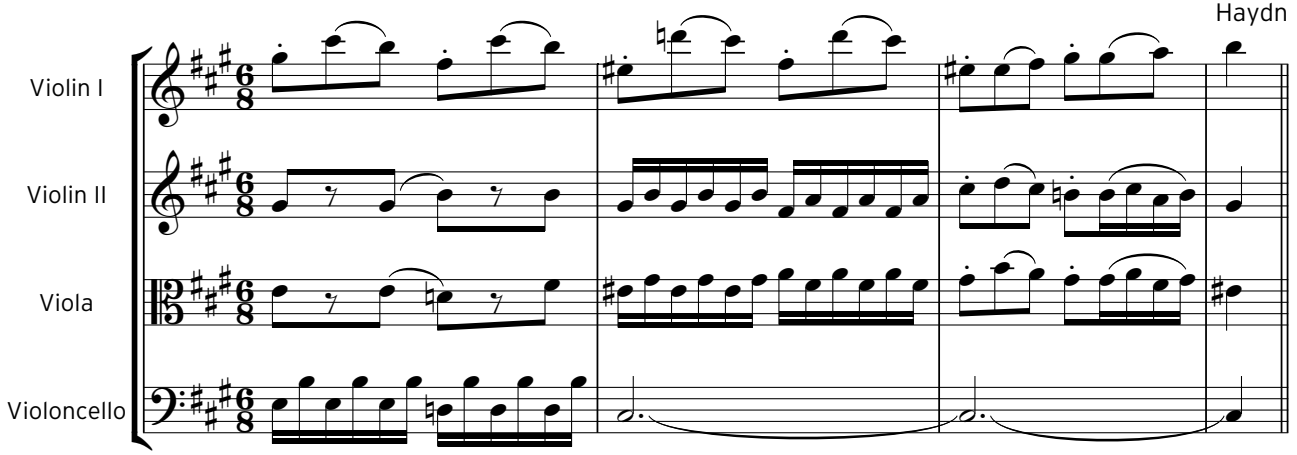

1 Transfer this string quartet phrase to close score.

Haydn

Section 6 (15 marks)

6.

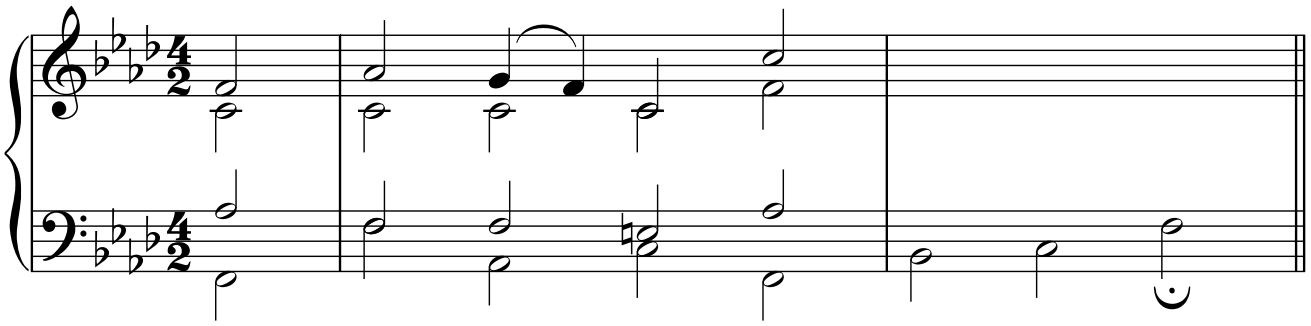

1 Label the chords of this phrase with Roman numerals below the stave and chord symbols above and complete it appropriately.

W Anchors

Section 7 (20 marks)

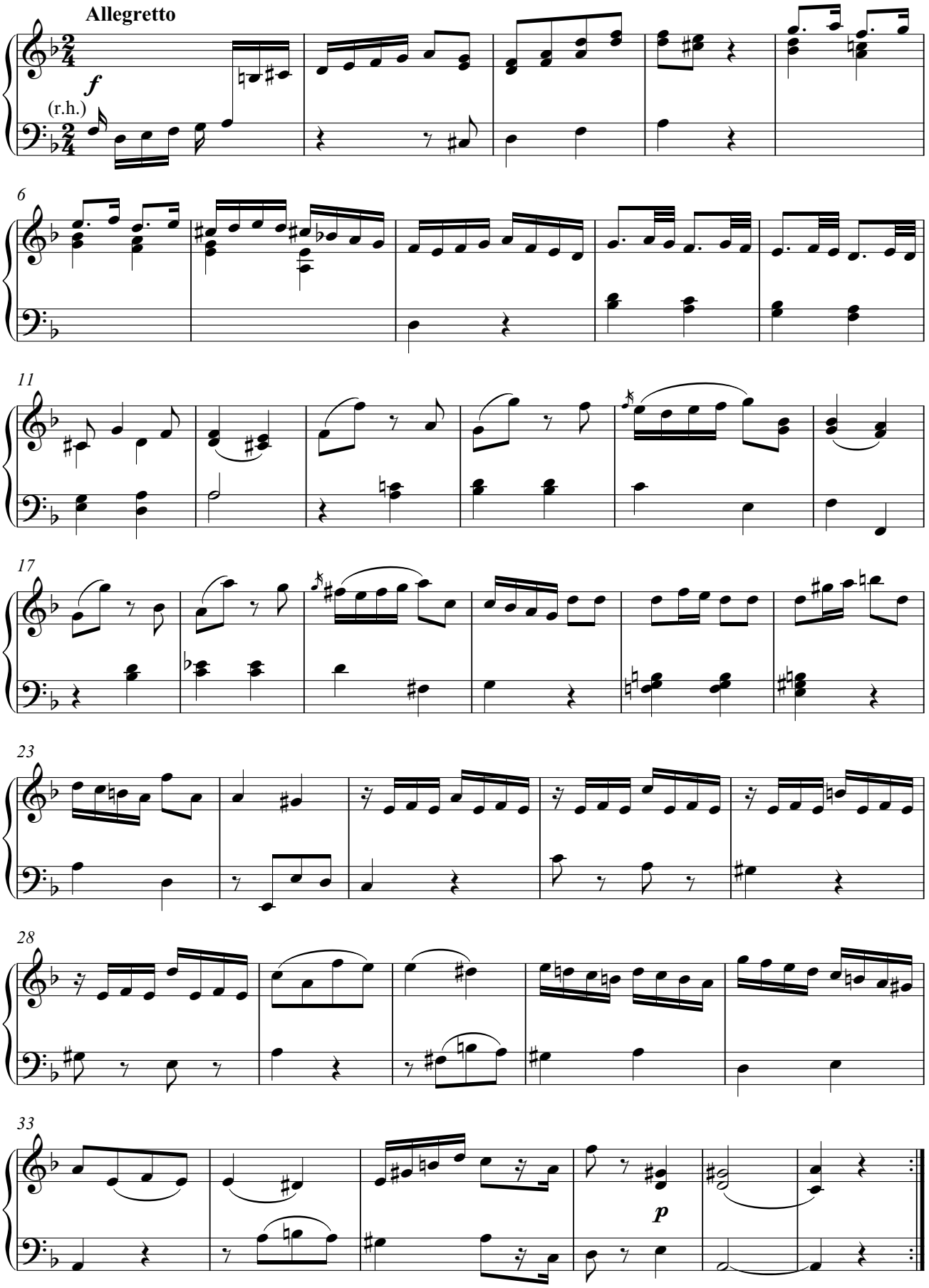

Look at the exposition of this short sonata-form movement and answer the questions on page 8.

Boxes for examiner's use only

7.1 In which key is the first subject? _____

7.2 Compare bars 5–8 and 9–12. _____

_____

_____

7.3 Through which keys does the music travel in the bridge passage? _____

_____

7.4 Comment on bars 13–16 and 17–20. _____

_____

7.5 How does the **G** in bar 17 function as a pivot note between the key in bar 16 and that reached in bar 20?

_____

_____

_____

7.6 In which bar does the second subject appear? _____

7.7 Circle two imperfect cadences.

7.8 Name three bars where the harmonic rhythm changes on each crotchet beat. _____

_____

7.9 Bracket (⌐¬) seven consecutive notes of D harmonic minor scale (treble part).

7.10 Which parts of a sonata-form movement come after the exposition?

_____

_____

_____